MALAPPURAM SAHODAYA APTITUDE TEST

Class: UKG **MSAT FINAL ROUND 2015-16** Date: 05.12.2015

Reg. No. | | | | | | | Name of the Student:……..

Name of the School:……Sign. of the student:……

Instruction: Write the answers in the question paper

I.

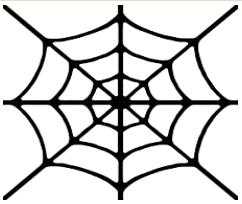

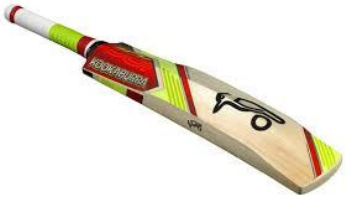

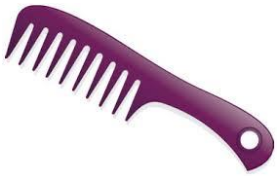

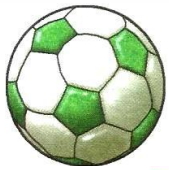

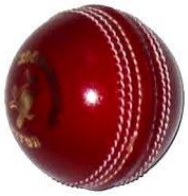

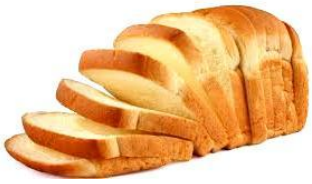

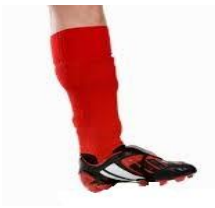

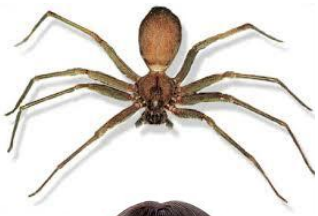

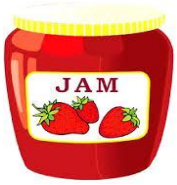

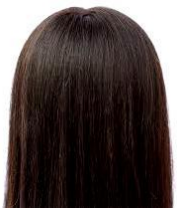

Connect the things that go together by drawing lines. 5

II.

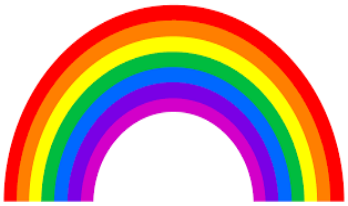

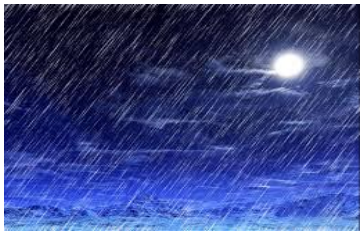

Identify these pictures and write their names. 3

a) ……. b)…….

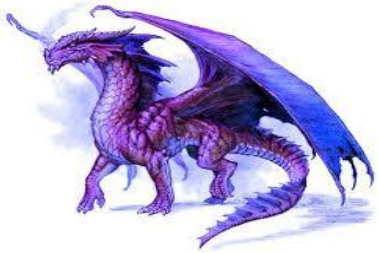

c) .....

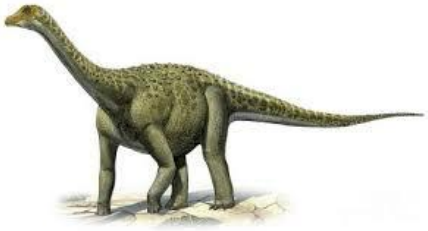

d) .....

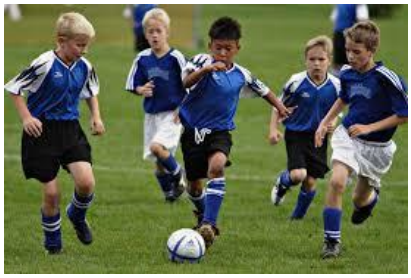

e) .....

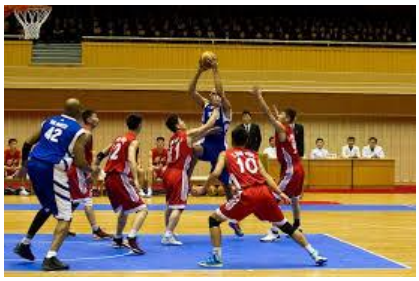

f) .....

III. Complete the 'fruit song' 5

fruit	a	papaya	seeds	an	apple

a) ..... makes you healthy.

It gives you energy.

b) An ..... or ..... guava.

c) An orange or a .....

Eat a fruit everyday

d) But don't throw the ..... away.

IV. Count the number of dots in each domino and fill the total. 4

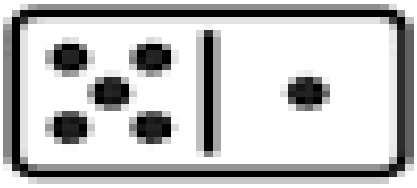

a) ..... + ... = ...

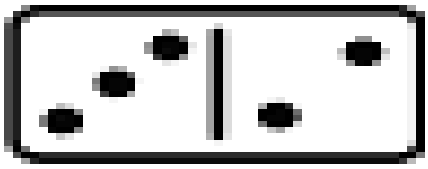

b) ..... + ... = ...

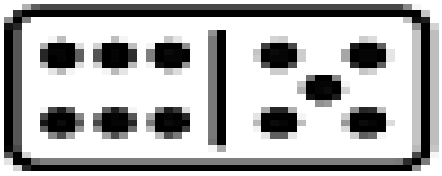

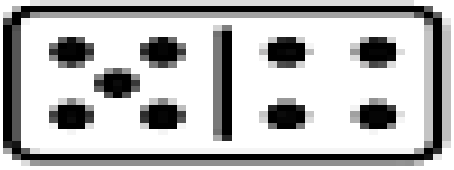

c) ..... + ... = ...

d) ..... + ... = ...

V. Use the information in the family tree to fill in the gaps 5

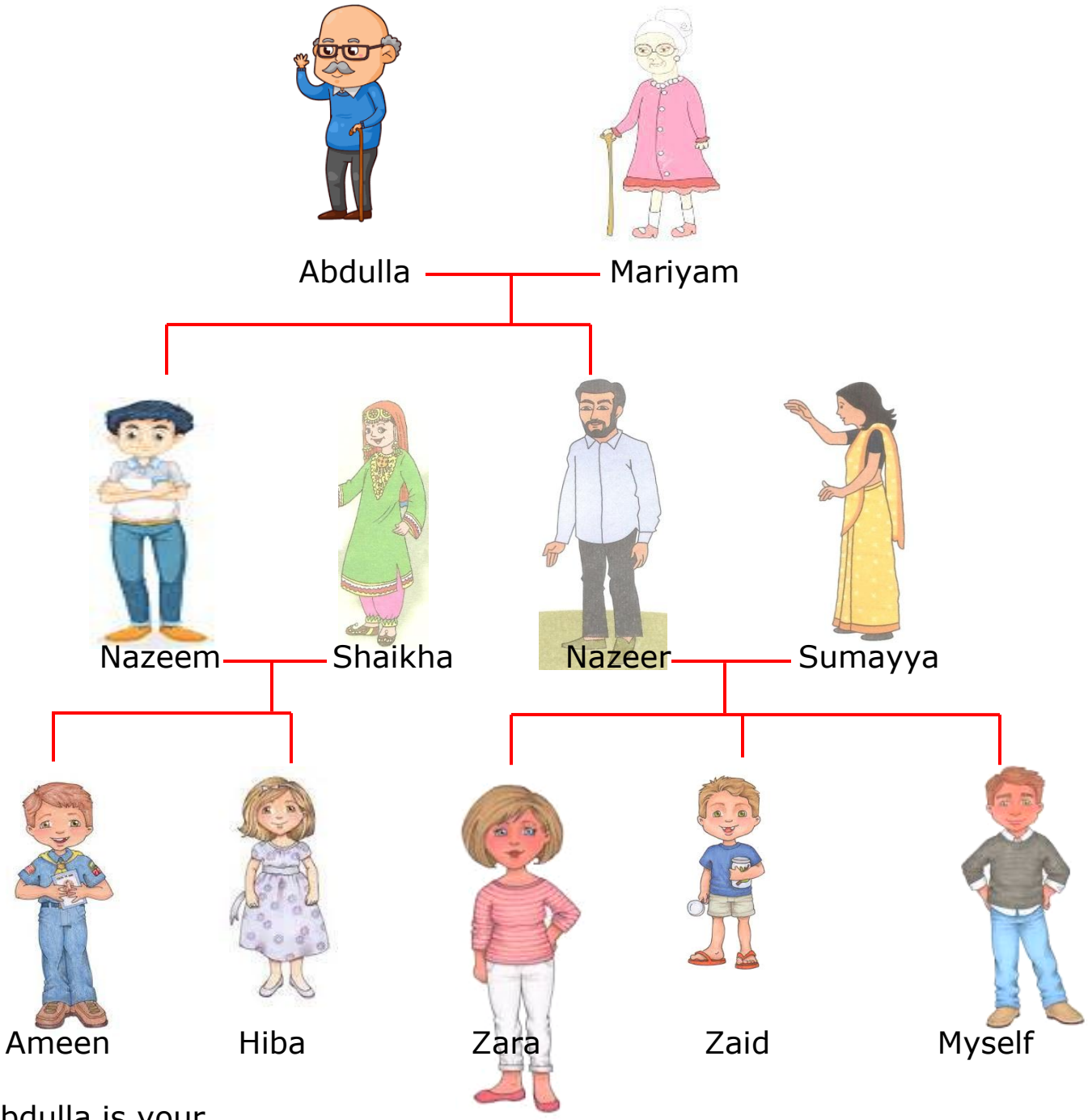

a) Abdulla is your .....

b) ..... is your mother.

c) Your younger brother is .....

d)..... is your uncle.

e) Ameen is your .....

VI. Complete the puzzles. 5

a)

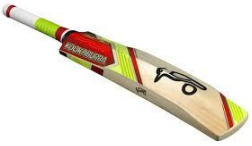

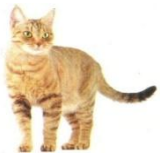

		b	
			t
c		t	

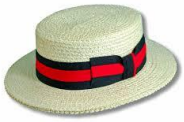

b)

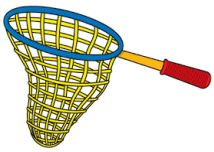

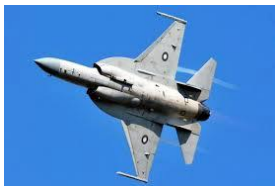

		n	
	p		t
		t	

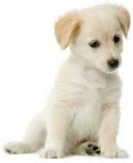

c)

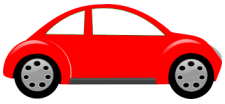

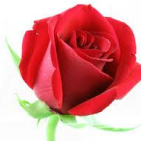

c	a		
		o	x
	w	e	

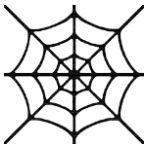

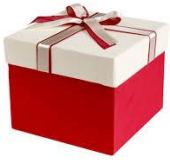

VII. Identify the picture and tick the correct description about it. Write who is he? 6

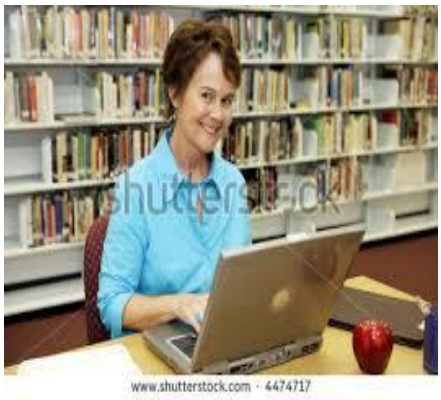		I help people to mend their shoes	I'm a .....
		I help people find books to read	I work in a .....
		I help people fit their taps and pipes	
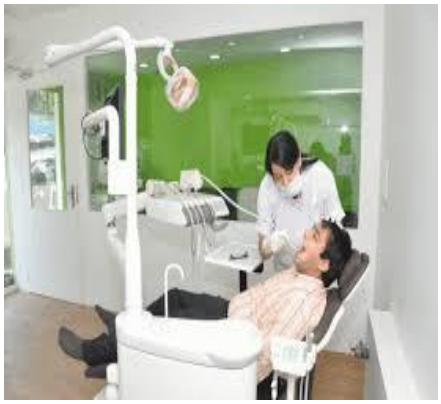		I help people fit their taps and pipes	I'm a .....
		I help people learn in a classroom	I work in a .....
		I help people take care of their teeth	
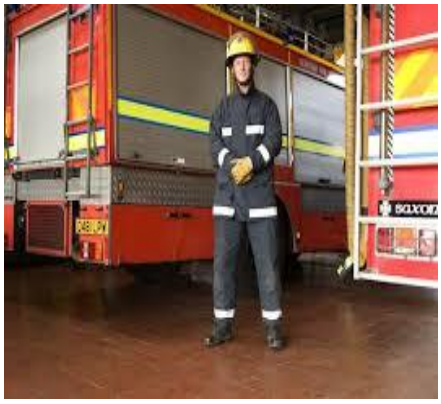		I help save people and fight fires	I'm a .....
		I help take care of sick people	I work at .....
		I help people find books to read	
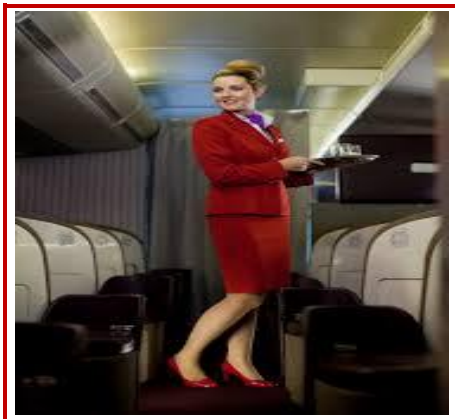		I help people to travel long distances	I'm a .....
		I help people safety and comfort during flight	I work in a .....
		I help people to fly an airliner	

VIII. Write the 5 senses that best fit each of the pictures below. 5

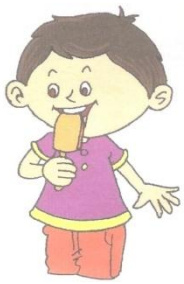

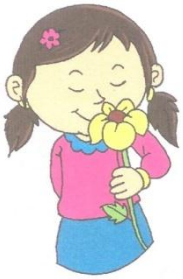

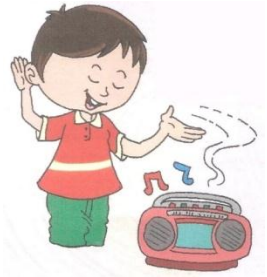

a) ..... b) ..... c) .....

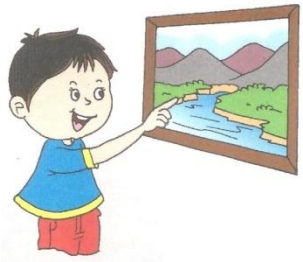

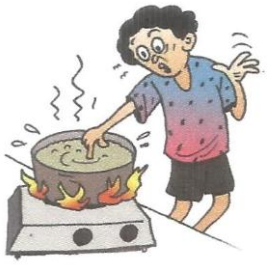

d)..... e).....

IX.

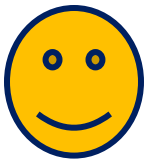

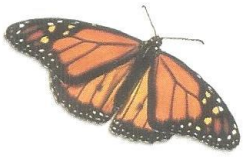

My Day at School. 3

My friends : .....

: .....

Today I felt : .....

Today at school, I learned

:.....

: .....

At crafts, I made a .....

X. Answer these. 6

a) The language in which "Jana Gana Mana" our National Anthem was written

b) Make 4 words from the given word below.

'ELEPHANT'

c) Insert the missing letter.

P	C	C
U	H	T
?	M	Y

d) Name the hottest planet in Solar System.

e) If Onam is to Pookalam; Diwali is to .....

f) Write the after and before number of :

[ ] **75** [ ] [ ] **100** [ ]

XI.

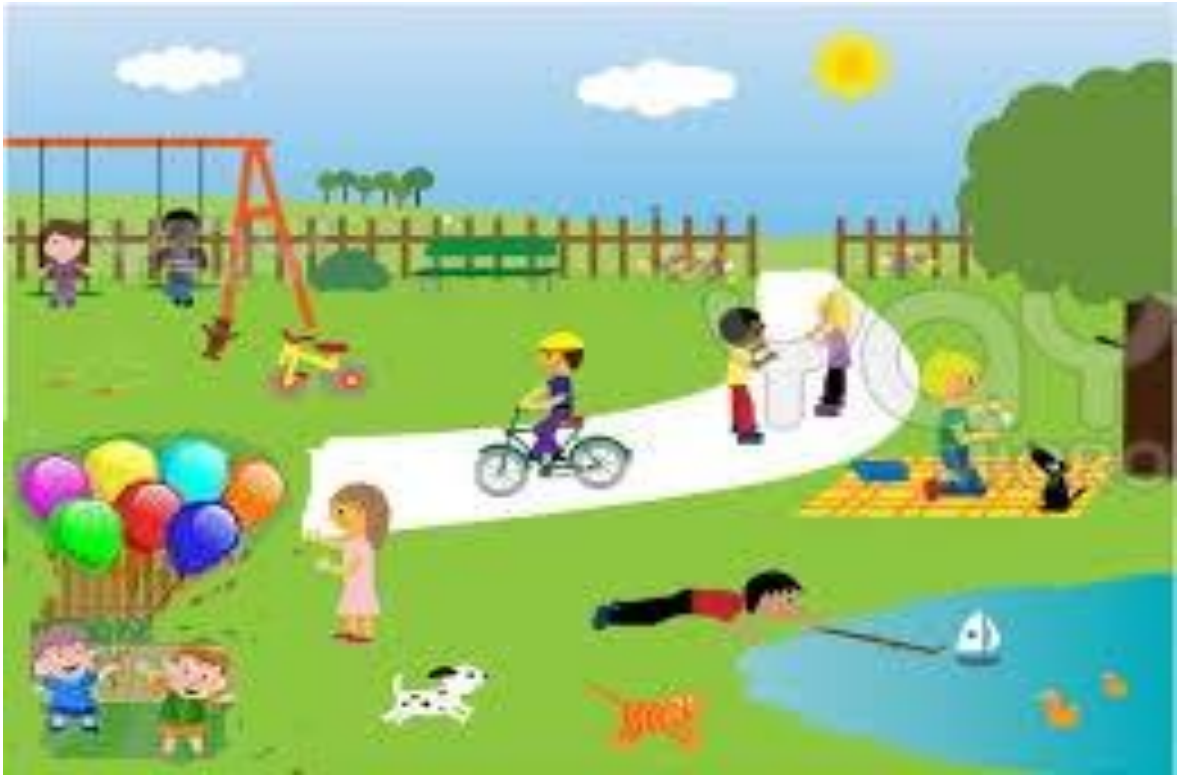

Observe the picture of the park and fill in the blanks with number names and symbols. 6 [ ]

a) There are ..... children in the park.

b) The number of balloons ..... (>, <, =) the number of children.

c) ..... children are sitting on the swing.

d) There are ..... balloons with the boy.

e) Number of trees outside the park ..... (>, <, =) number of trees inside the park.

f) Number of benches in the park .....

XII.

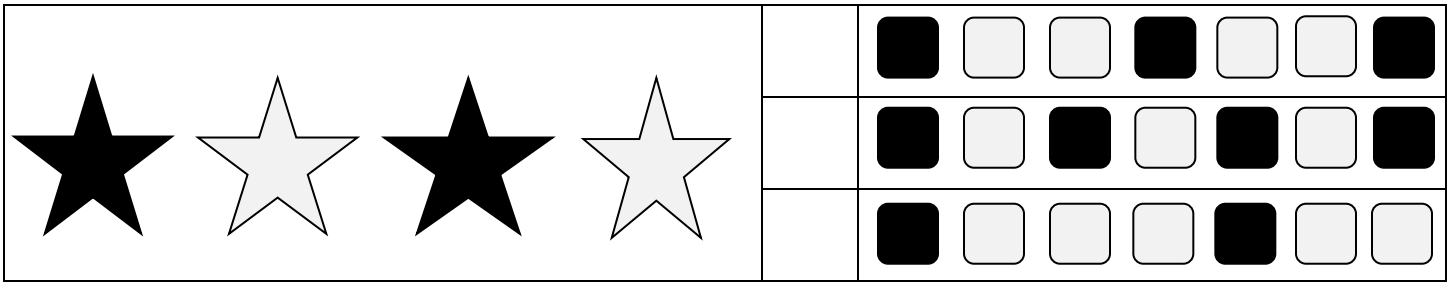

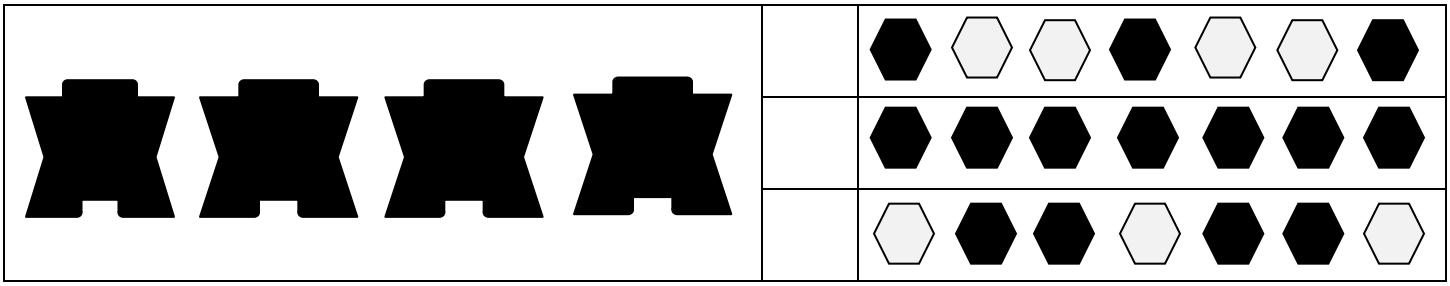

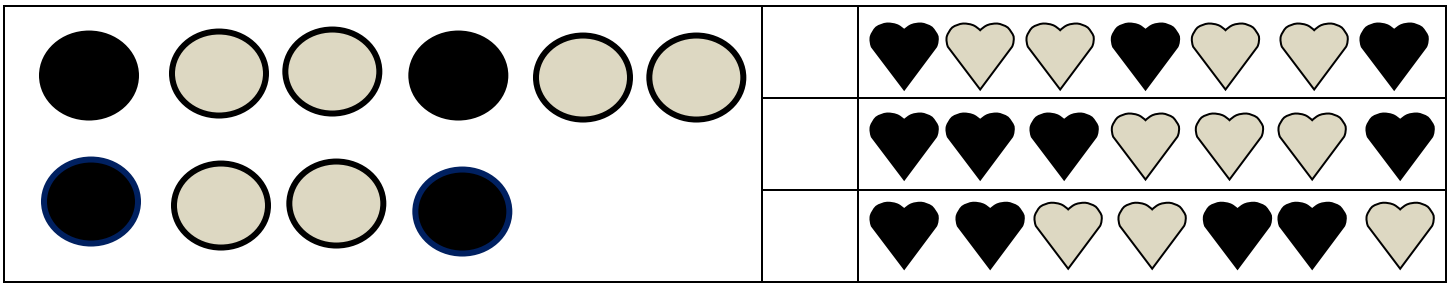

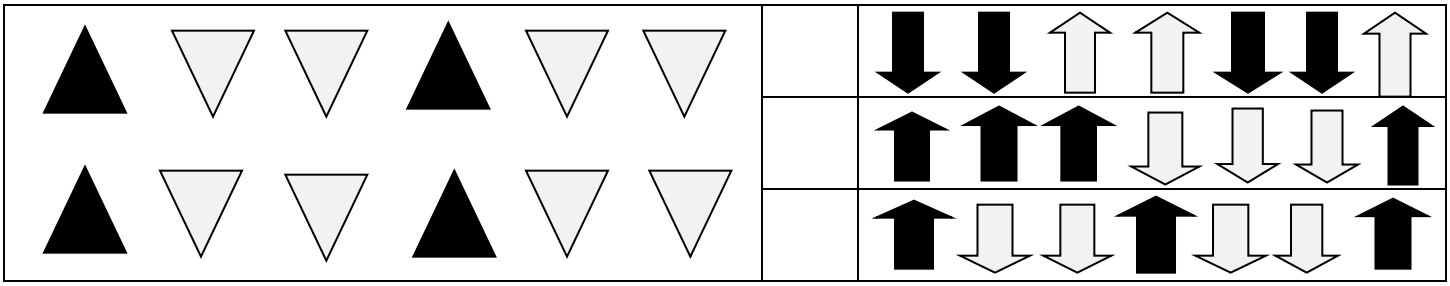

Sort out and tick the pattern on the right that is similar to that on the left. 4

XIII. After, Before, In Between. 3

a)

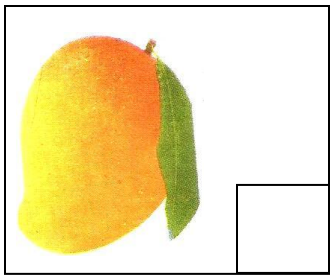

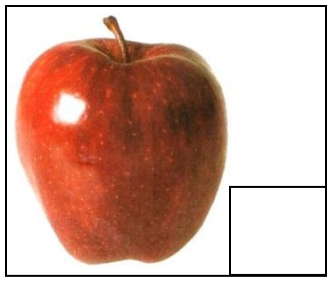

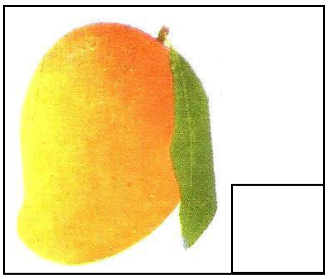

Tick (√) the mango that comes before the apple.

b)

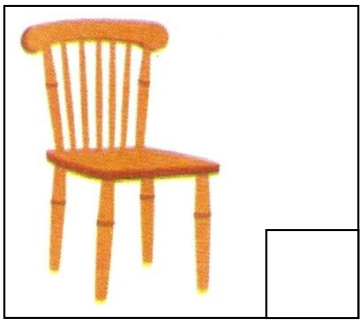

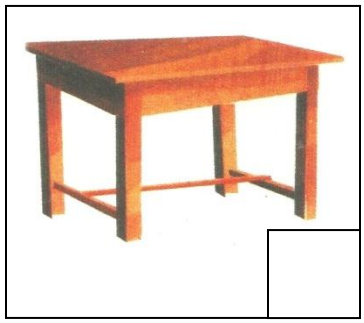

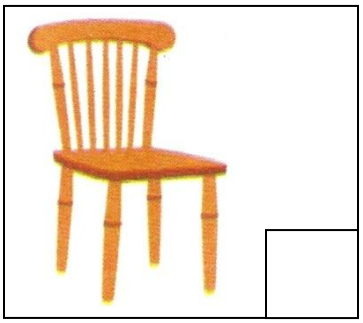

Tick (√) the chair that comes after the table.

c)

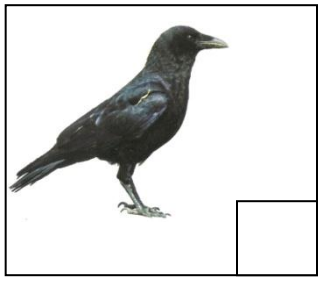

Tick (√) the duck in between the crow and hen.

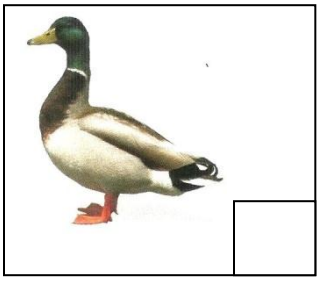

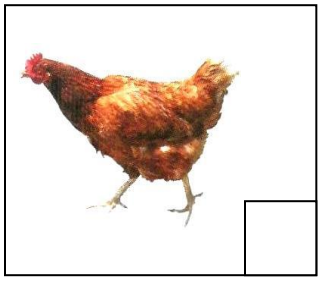

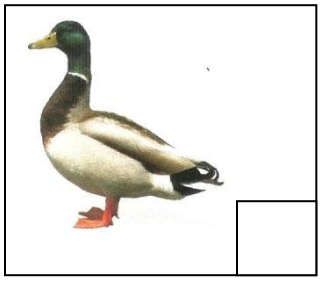